Drawing Pie Charts

SCAN ME

REVISE THIS TOPIC

CHECK YOUR ANSWERS

SCAN ME

1

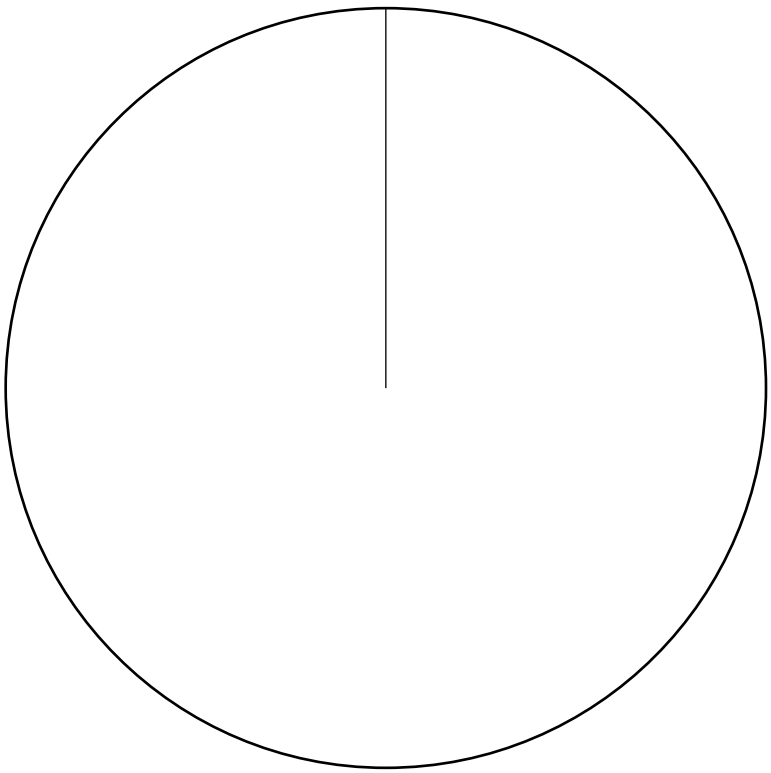

The table below shows information about how students from class travel to school.

Transport	Frequency
Car	14
Bike	4
Walk	10
Bus	2

Draw an accurate pie chart for this information.

(Total for Question 1 is 3 marks)

www.1stclassmaths.com

© 1stclassmaths

@1stclassmaths

2

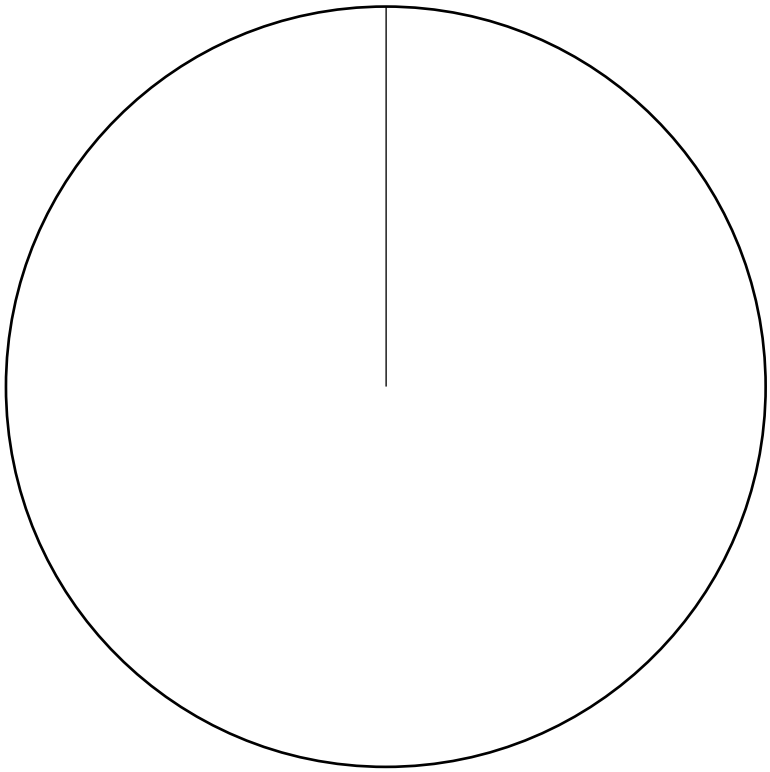

The table below shows information about the favourite pet of students from a class.

Pet	Frequency
Dog	9
Cat	9
Hamster	4
Other	2

Draw an accurate pie chart for this information.

(Total for Question 2 is 3 marks)

www.1stclassmaths.com © 1stclassmaths Solutions

3

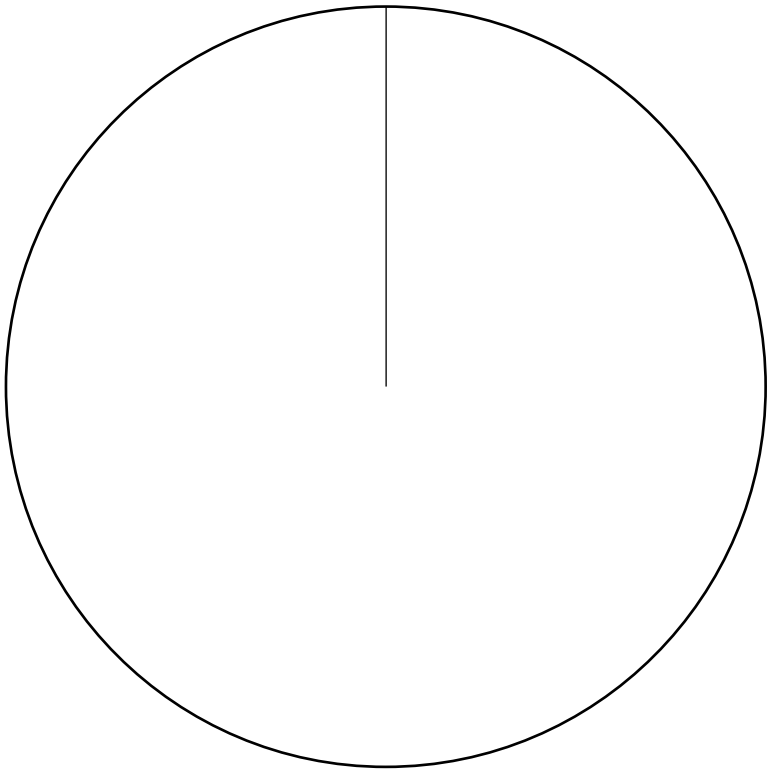

The table below shows information about how many wins different football teams had.

Team	Number of Wins
United	4
Albion	6
City	3
Rovers	7

Draw an accurate pie chart for this information.

(Total for Question 3 is 3 marks)

www.1stclassmaths.com © 1stclassmaths Solutions

4

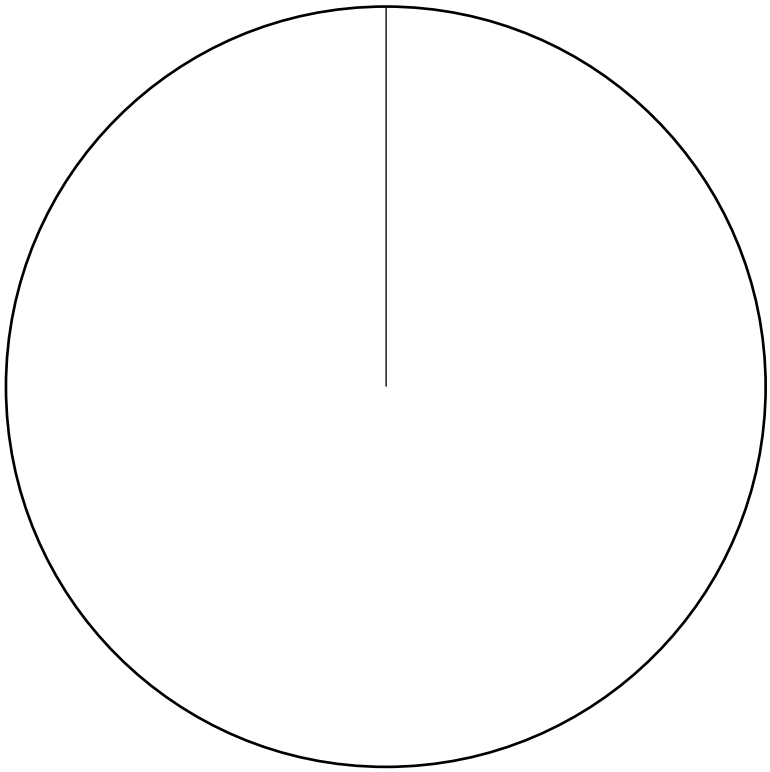

The table below shows information about how many TikTok followers some friends have.

Person	Frequency
Carly	300
Rachel	700
Rhia	200

Draw an accurate pie chart for this information.

(Total for Question 4 is 3 marks)

www.1stclassmaths.com © 1stclassmaths Solutions

5

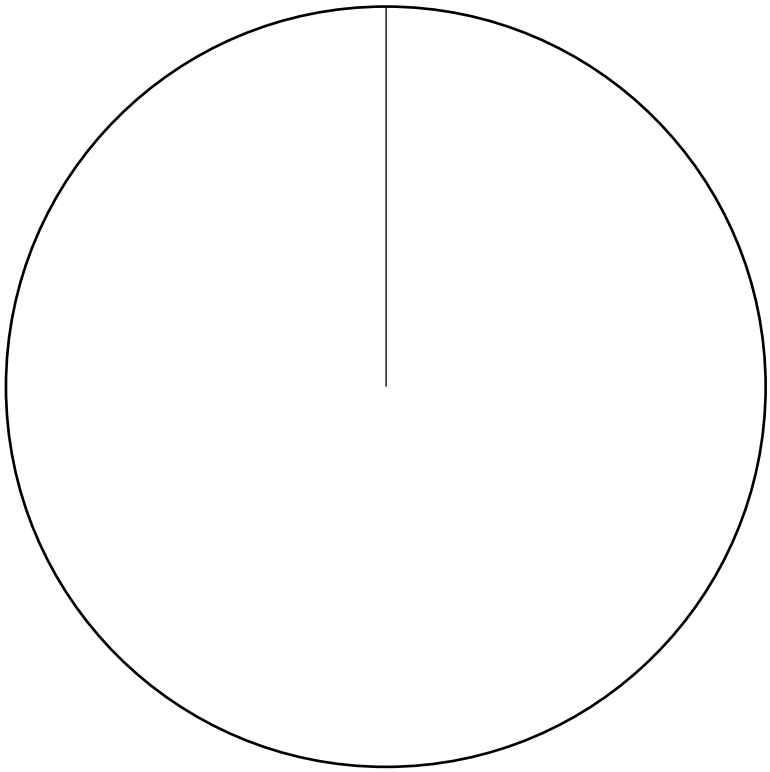

The table below shows information about the number of students in different year groups.

Year Group	Number of students
Y7	208
Y8	198
Y9	166
Y10	148

Draw an accurate pie chart for this information.

(Total for Question 5 is 3 marks)

www.1stclassmaths.com © 1stclassmaths Solutions

6

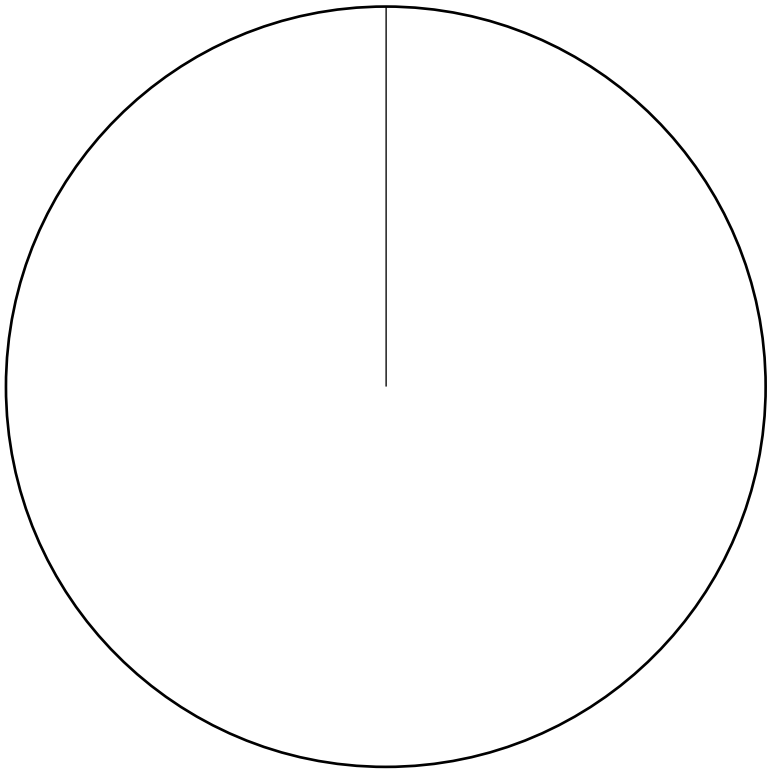

The table below shows information about the favourite subject of some students

Subject	Frequency
Maths	28
English	10
Science	13
Other	9

Draw an accurate pie chart for this information.

(Total for Question 6 is 3 marks)

www.1stclassmaths.com © 1stclassmaths Solutions

7

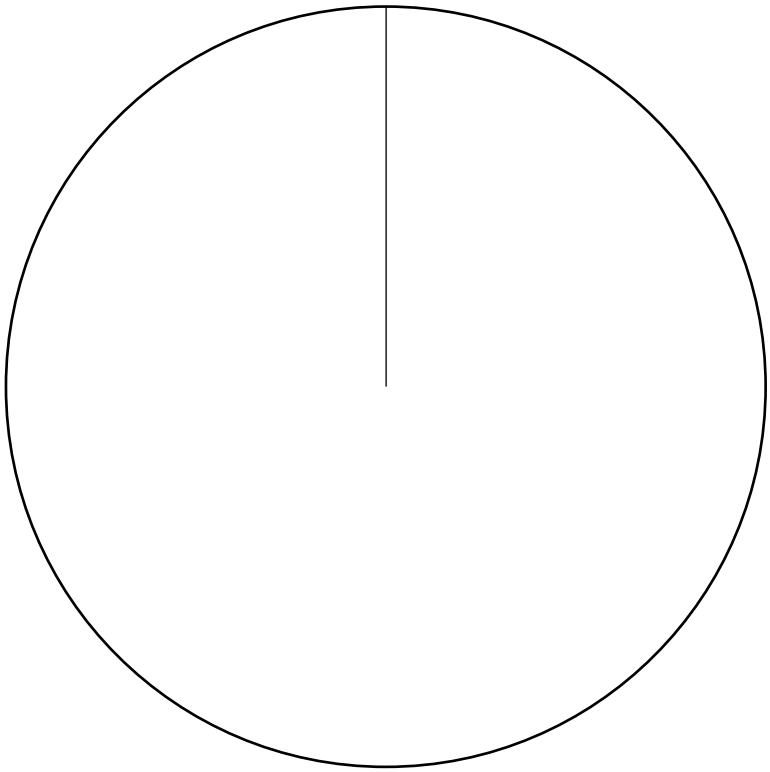

The table below shows information about the ages of people visiting a shop during a 1 hour period.

Age Group	Frequency
0-20	11
21-40	6
41-60	13
60+	15

Draw an accurate pie chart for this information.

(Total for Question 7 is 3 marks)

www.1stclassmaths.com © 1stclassmaths Solutions

8

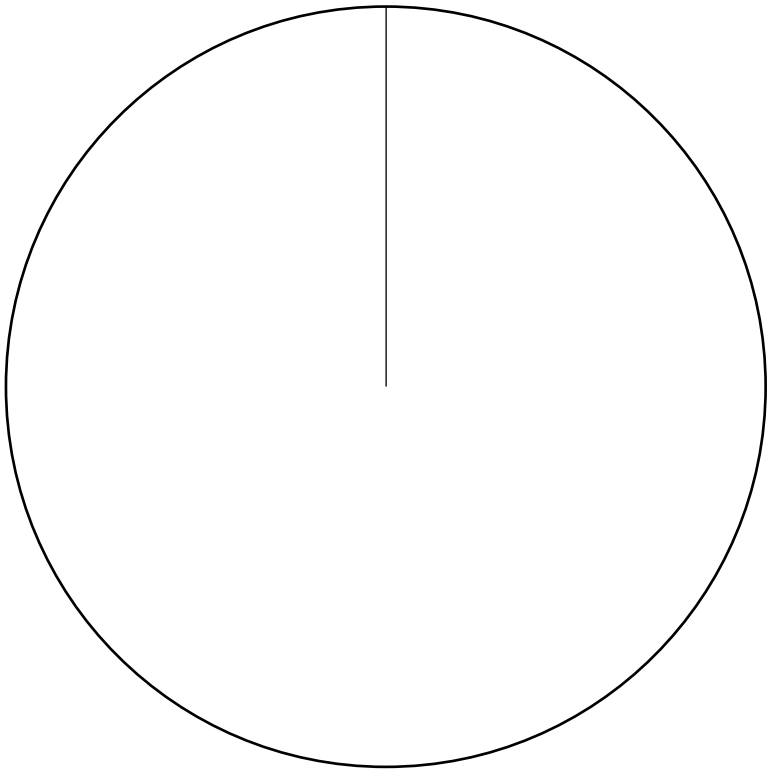

The table below shows information about the populations of some cities.

City	Population (thousands)
Bath	92
Oxford	152
Swansea	236

Draw an accurate pie chart for this information.

(Total for Question 8 is 3 marks)

www.1stclassmaths.com © 1stclassmaths Solutions